NORTHLANDS AND SUNFIELD CITY SCHOOL

MATHEMATICS

CHAPTER: MASS (evaluation questions)

GRADE 2

PREPARED BY: (Ms Mehreen and Ms Jhena)

NAME:_____

Question 1:

(a)

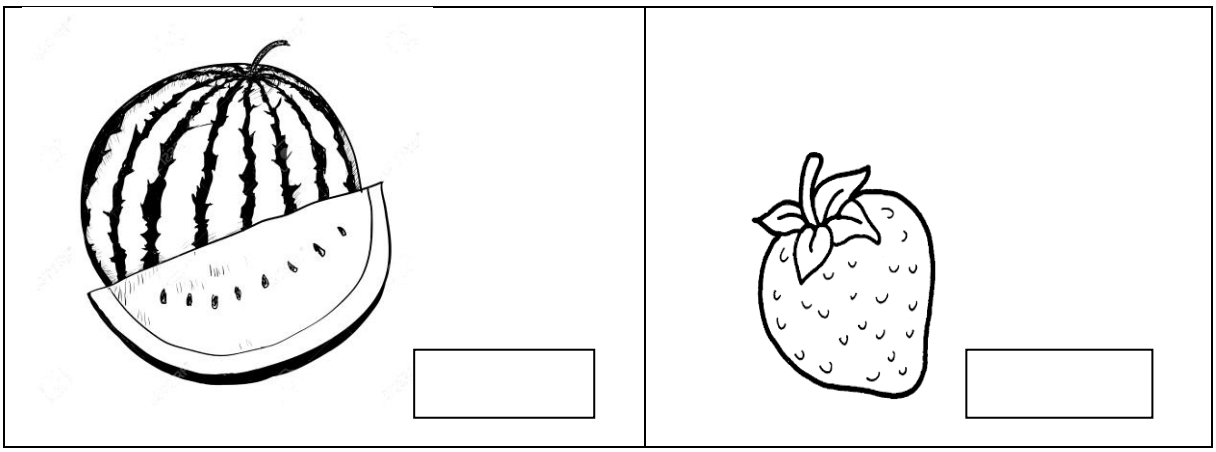

Cross the lighter fruit.

(b)

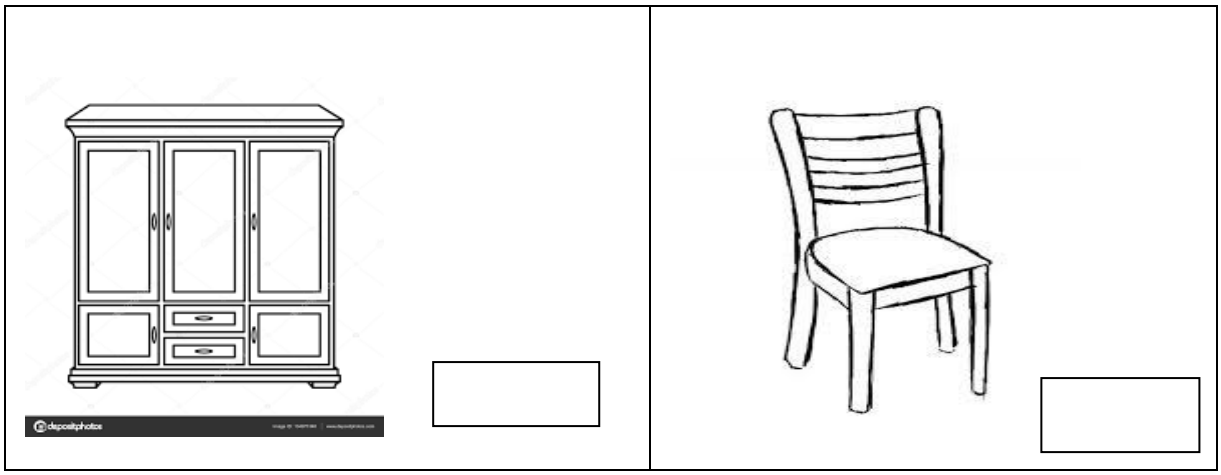

Tick the heavier object.

(c) Colour the heavier animal.

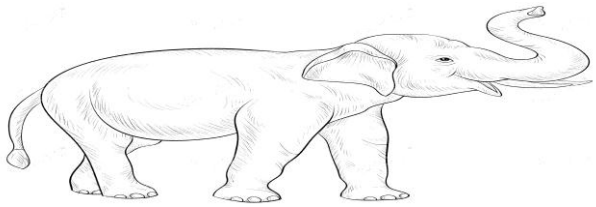	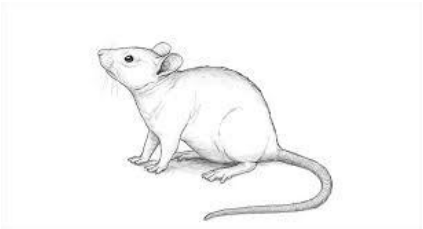

Question 2:

(a) Draw a heavy and light object on the lids; **a chair and a pencil.**

(b)

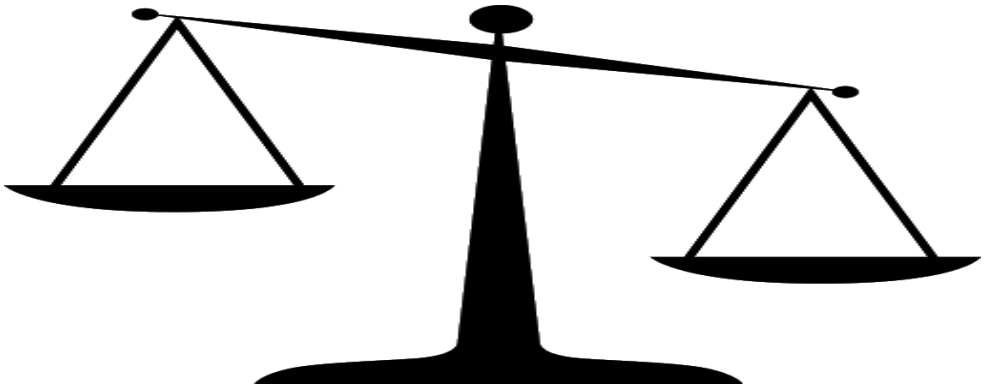

Colour the lighter object.

Question 3:

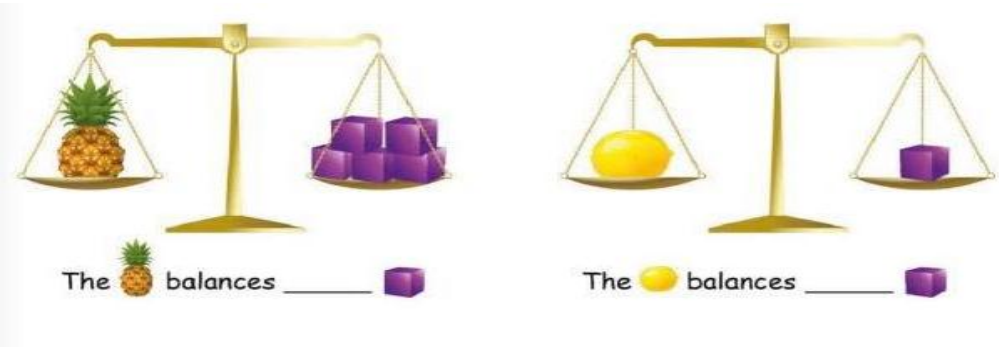

Complete the following.

a. How many blocks does each fruit balance?

Question 4:

Work out.

(a)

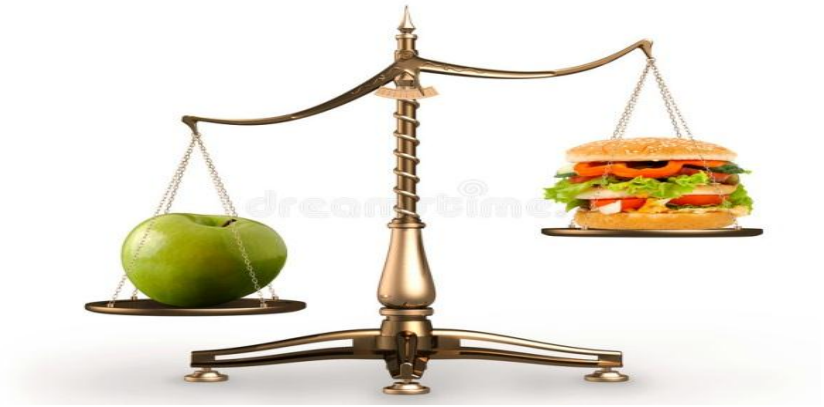

Circle the object that will move the scale down.

(b)

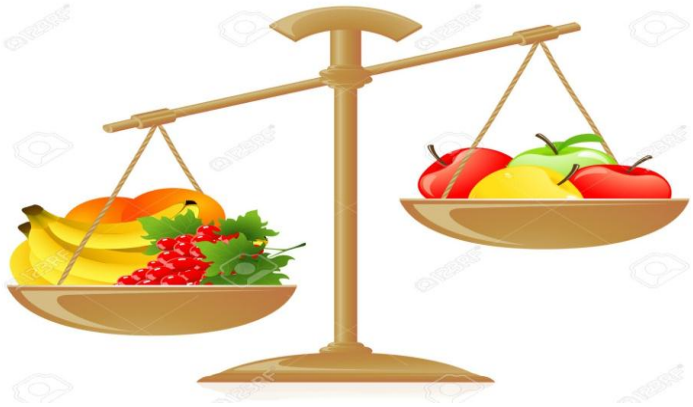

Cross the lighter lid.

(c)

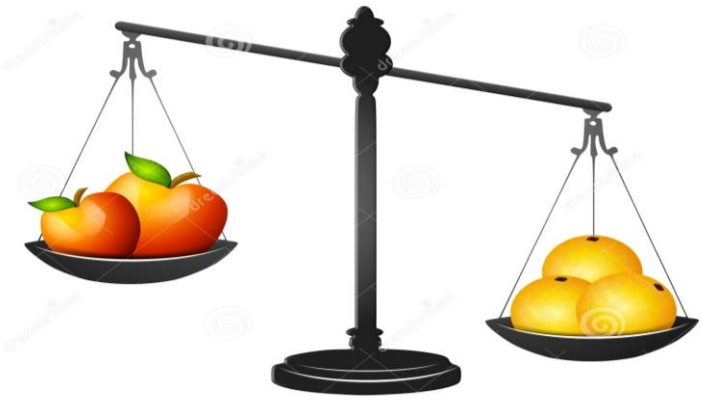

Tick the heavier lid.

(d)

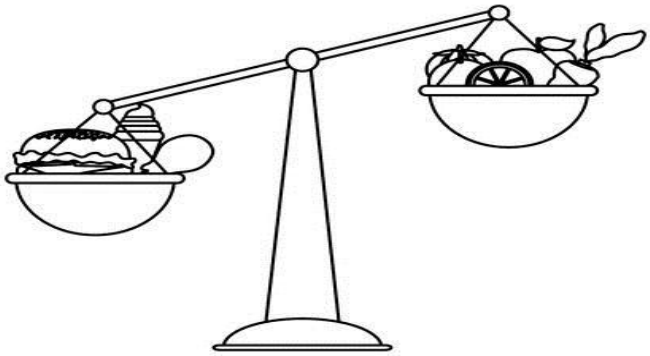

colour the lighter lid.

Question 5:

I write **heavier** or **lighter** in the space provided below.

(a) 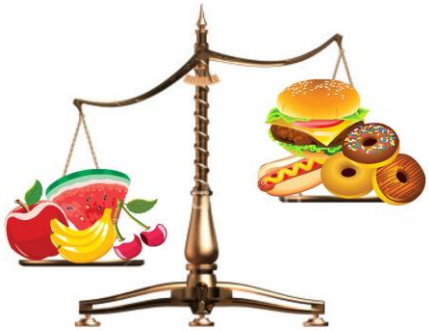	The burgers are _____ than the fruits. The fruits are _____ than the burgers.
(b) 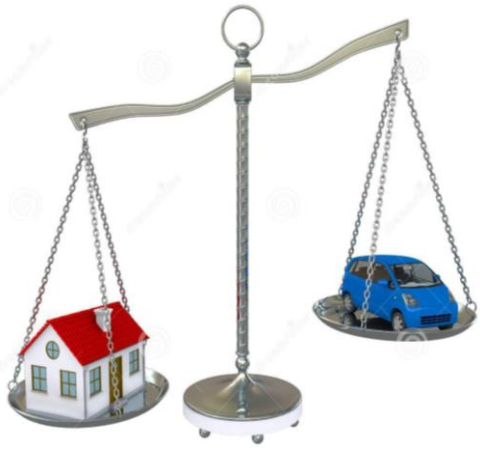	The house is _____ than the blue car. The blue car is _____ than the house.